5 - 3 = __

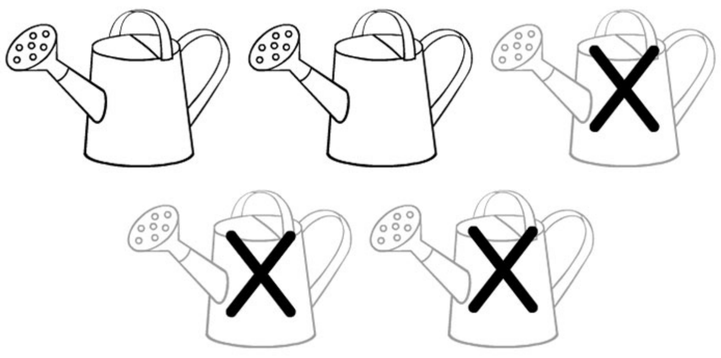

8 - 3 = __

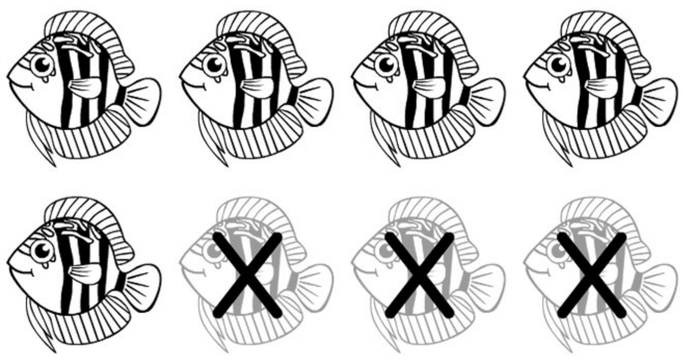

8 - 5 = __

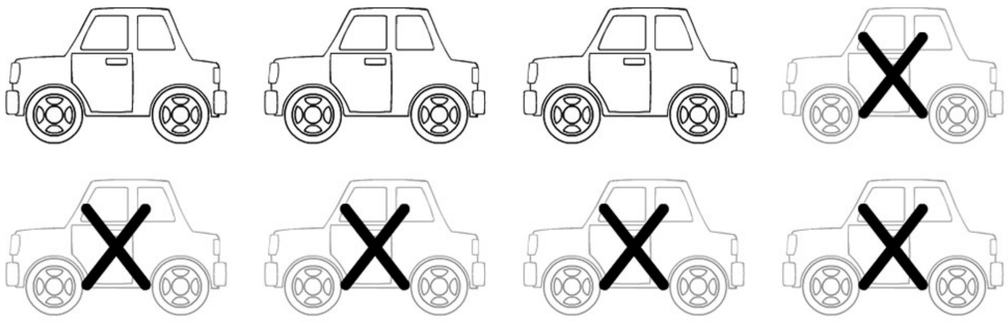

9 - 7 = __

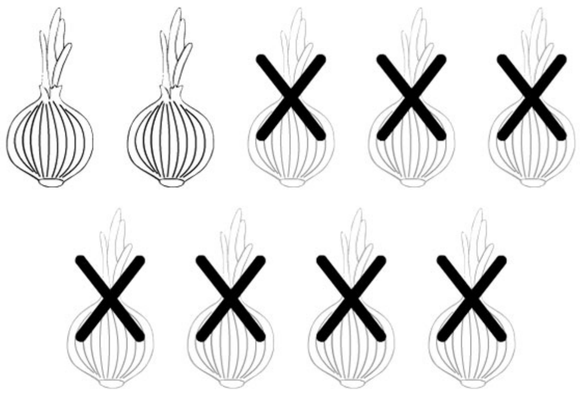

4 - 2 = __

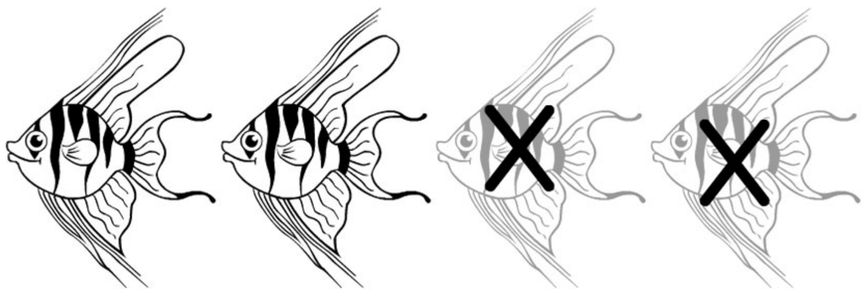

6 - 5 = __

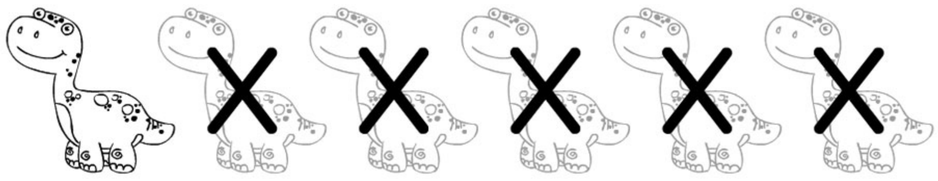

9 - 4 = __

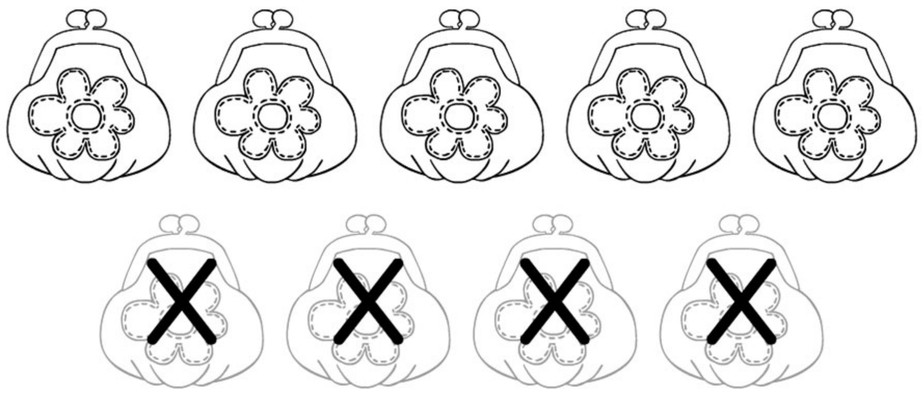

8 - 1 = __

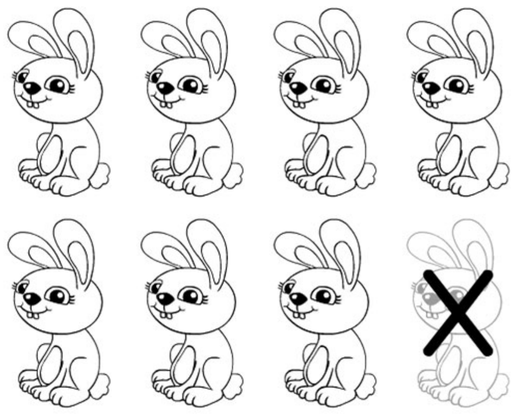

10 - 3 = __

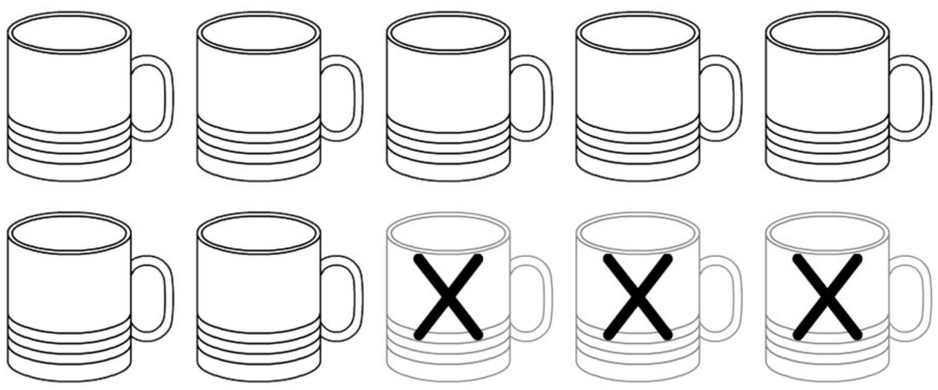

10 - 2 = __

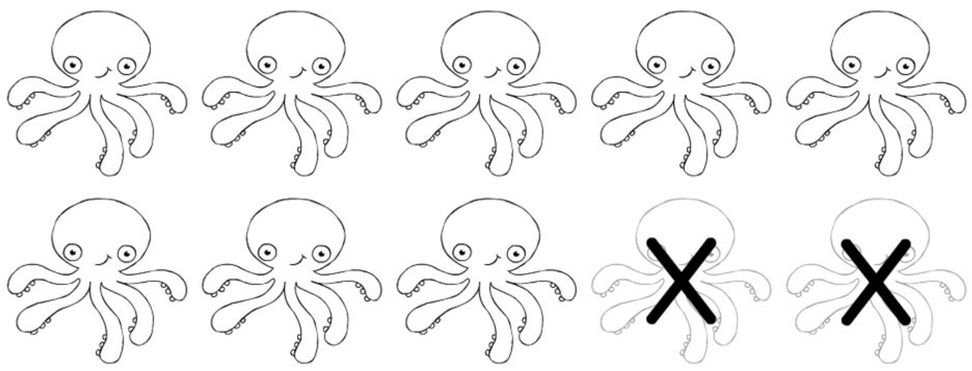

© 2013 123kidsfun.com